PAPER : IIT-JAM 2022

PHYSICS-PH

1. **Section-A contains 30 Multiple Choice Questions (MCQ). Each question has 4 choices (a), (b), (c) and (d), for its answer, out of which ONLY ONE is correct. From Q.1 to Q.10 carries 1 Marks and Q.11 to Q.30 carries 2 Marks each.**
2. **Section-B contains 10 Multiple Select Questions(MSQ). Each question has 4 choices (a), (b), (c) and (d) for its answer, out of which ONE or MORE than ONE is/are correct. For each correct answer you will be awarded 2 marks.**
3. **Section-C contains 20 Numerical Answer Type (NAT) questions. From Q.41 to Q.50 carries 1 Mark each and Q.51 to Q.60 carries 2 Marks each. For each NAT type question, the value of answer in between 0 to 9.**
4. **In all sections, questions not attempted will result in zero mark. In Section–A (MCQ), wrong answer will result in negative marks. For all 1 mark questions, 1/3 marks will be deducted for each wrong answer. For all 2 marks questions, 2/3 marks will be deducted for each wrong answer. In Section–B (MSQ),there is no negative and no partial marking provisions. There is no negative marking in Section–C (NAT) as well.**

SECTION-A

Multiple Choice Questions (MCQ)

Q.1 To Q.10 : Each carry ONE mark

1. The equation $z^2 + \bar{z}^2 = 4$ in the complex plane (where $\bar{z}$ is the complex conjugate of z) represents:
(a) Ellipse (b) Hyperbola (c) Circle of radius 2 (d) Circle of radius 4

2. A rocket (S') moves at a speed $c/2$ m/s along the positive x-axis, where c is the speed of light. When it crosses the origin, the clocks attached to the rocket and the one with a stationary observer (S) located at $x = 0$ are both set to zero. If S observers an event at (x, t), the same event occurs in the S' frame at

(a) $x' = \frac{2}{\sqrt{3}}\left(x - \frac{ct}{2}\right)$ and $t' = \frac{2}{\sqrt{3}}\left(t - \frac{x}{2c}\right)$ (b) $x' = \frac{2}{\sqrt{3}}\left(x + \frac{ct}{2}\right)$ and $t' = \frac{2}{\sqrt{3}}\left(t - \frac{x}{2c}\right)$

(c) $x' = \frac{2}{\sqrt{3}}\left(x - \frac{ct}{2}\right)$ and $t' = \frac{2}{\sqrt{3}}\left(t + \frac{x}{2c}\right)$ (d) $x' = \frac{2}{\sqrt{3}}\left(x + \frac{ct}{2}\right)$ and $t' = \frac{2}{\sqrt{3}}\left(t + \frac{x}{2c}\right)$

3. Consider a classical ideal gas of N molecules in equilibrium at temperature T. Each molecule has two energy levels, $-\varepsilon$ and ε. The mean energy of the gas is

(a) 0 (b) $N\varepsilon \tanh\left(\frac{\varepsilon}{k_B T}\right)$ (c) $-N\varepsilon \tanh\left(\frac{\varepsilon}{k_B T}\right)$ (d) $\frac{\varepsilon}{2}$

4. At temperature T, let β and κ denote the volume expansivity and isothermal compressibility of a gas, respectively. Then β/κ is equal to

(a) $\left(\frac{\partial P}{\partial T}\right)_V$ (b) $\left(\frac{\partial P}{\partial V}\right)_T$ (c) $\left(\frac{\partial T}{\partial P}\right)_V$ (d) $\left(\frac{\partial T}{\partial V}\right)_P$

CAREER ENDEAVOUR

5. The resultant of the binary subtraction 1110101 – 0011110 is
(a) 1001111 (b) 1010111 (c) 1010011 (d) 1010001

6. Consider a particle trapped in a 3-D potential well such that $U(x, y, z) = 0$ for $0 \le x \le a,\ 0 \le y \le a,\ 0 \le z \le a$ and $U(x, y, z) = \infty$ everywhere else. The degeneracy of the 5th excited state is
(a) 1 (b) 3 (c) 6 (d) 9

7. A particle of mass m and angular momentum L moves in space where its potential energy is

$$U(r) = kr^2;\ (k > 0) \text{ and } r \text{ is the radial coordinate.}$$

If the particle moves in a circular orbit, then the radius of the orbit is
(a) $\left(\frac{L^2}{mk}\right)^{1/4}$ (b) $\left(\frac{L^2}{2mk}\right)^{1/4}$ (c) $\left(\frac{2L^2}{mk}\right)^{1/4}$ (d) $\left(\frac{4L^2}{mk}\right)^{1/4}$

8. Consider a two-dimensional force field:
$\vec{F}(x, y) = (5x^2 + ay^2 + bxy)\,\hat{x} + (4x^2 + 4xy + y^2)\,\hat{y}$
If the force field is conservative, then the values of 'a' and 'b' are:
(a) $a = 2$ and $b = 4$ (b) $a = 2$ and $b = 8$ (c) $a = 4$ and $b = 2$ (d) $a = 8$ and $b = 2$

9. Consider an electrostatic field $\vec{E}$ in a region of space. Identify the INCORRECT statement.
(a) The work done in moving a charge in a closed path inside the region is zero.
(b) The curl of $\vec{E}$ is zero.
(c) The field can be expressed as the gradient of a scalar potential.
(d) The potential difference between any two points in the region is always zero.

10. Which one of the following figures correctly depicts the intensity distribution for Fraunhofer diffraction due to a single slit ? Here, x denotes the distance from the centre of the central fringe and I denotes the intensity.

(a)
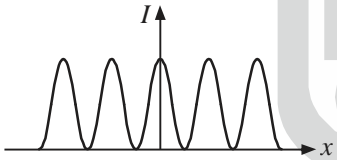

(b)
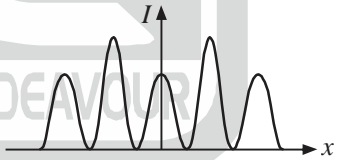

(c)
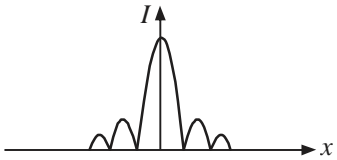

(d)
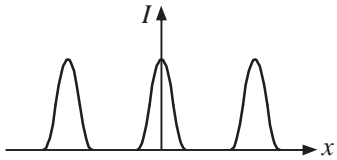

Q.11 To Q.30 : Each carry TWO marks

11. The function $f(x) = e^{\sin x}$ is expanded as a Taylor series in x, around $x = 0$, in the form $f(x) = \sum_{n=0}^{\infty} a_n x^n$. The value of $a_0 + a_1 + a_2$ is
(a) 0 (b) 3/2 (b) 5/2 (d) 5

12. Consider a unit circle C in the xy-plane, centered at the origin. The value of the integral

$$\oint \left[(\sin x - y)\,dx - (\sin y - x)\,dy\right]$$

over the circle C, traversed anticlockwise, is

(a) 0 (b) 2π (c) 3π (d) 4π

13. The current through a series RL circuit, subjected to a constant emf ε, obeys $L\frac{di}{dt} + iR = \varepsilon$. Let $L = 1\,\text{mH}$, $R = 1\,\text{k}\Omega$ and $\varepsilon = 1\,\text{V}$. The initial condition is $i(0) = 0$. At t = 1 μs, the current in mA is

(a) $1 - 2e^{-2}$ (b) $1 - 2e^{-1}$ (c) $1 - e^{-1}$ (d) $2 - 2e^{-1}$

14. An ideal gas in equilibrium at temperature T expands isothermally to twice its initial volume. If $\Delta S, \Delta U$ and ΔF denote the changes in its entropy, internal energy and Helmholtz free energy respectively, then

(a) $\Delta S < 0,\ \Delta U > 0,\ \Delta F < 0$ (b) $\Delta S > 0,\ \Delta U = 0,\ \Delta F < 0$

(c) $\Delta S < 0,\ \Delta U = 0,\ \Delta F > 0$ (d) $\Delta S > 0,\ \Delta U > 0,\ \Delta F = 0$

15. In a dilute gas, the number of molecules with free path length $\geq x$ is given by $N(x) = N_0\, e^{-x/\lambda}$, where N_0 is the total number of molecules and λ is the mean free path. The fraction of molecules with free path lengths between λ and 2λ is

(a) $\frac{1}{e}$ (b) $\frac{e}{e-1}$ (c) $\frac{e^2}{e-1}$ (d) $\frac{e-1}{e^2}$

16. Consider a quantum particle trapped in a 1-D potential well in the region $\left[-\frac{L}{2} < x < \frac{L}{2}\right]$, with infinitely high barriers at $x = -\frac{L}{2}$ and $x = \frac{L}{2}$. The stationary wave function for the ground state is $\psi(x) = \sqrt{\frac{2}{L}}\cos\left(\frac{\pi x}{L}\right)$. The uncertainties in momentum and position satisfy

(a) $\Delta p = \frac{\pi\hbar}{L}$ and $\Delta x = 0$ (b) $\Delta p = \frac{2\pi\hbar}{L}$ and $0 < \Delta x < \frac{L}{2\sqrt{3}}$

(c) $\Delta p = \frac{\pi\hbar}{L}$ and $\Delta x > \frac{L}{2\sqrt{3}}$ (d) $\Delta p = 0$ and $\Delta x = \frac{L}{2}$

17. Consider a particle of mass m moving in a plane with a constant radial speed $\dot{r}$ and a constant angular speed $\dot{\theta}$. The acceleration of the particle in (r, θ) coordinates is

(a) $2r\dot{\theta}^2\hat{r} - \dot{r}\dot{\theta}\hat{\theta}$ (b) $-r\dot{\theta}^2\hat{r} + 2\dot{r}\dot{\theta}\hat{\theta}$ (c) $\ddot{r}\hat{r} + r\ddot{\theta}\hat{\theta}$ (d) $\ddot{r}\theta\hat{r} + r\ddot{\theta}\hat{\theta}$

18. A planet of mass m moves in an elliptical orbit. Its maximum and minimum distances from the Sun are R and r, respectively. Let G denote the universal gravitational constant, and M the mass of the Sun. Assuming $M \gg m$, the angular momentum of the planet with respect to the center of the Sun is

(a) $m\sqrt{\frac{2GMRr}{(R+r)}}$ (b) $m\sqrt{\frac{GMRr}{2(R+r)}}$ (c) $m\sqrt{\frac{GMRr}{(R+r)}}$ (d) $2m\sqrt{\frac{2GMRr}{(R+r)}}$

19.

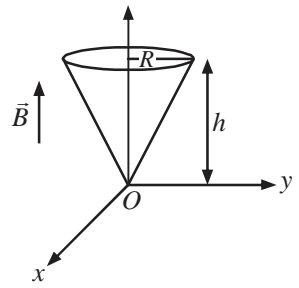

Consider a conical region of height h and base radius R with its vertex at the origin. Let the outward normal to its base be along the positive z-axis, as shown in the figure.

A uniform magnetic field, $\vec{B} = B_0\hat{z}$ exists everywhere. Then the magnetic flux through the base (ϕ_b) and that through the curved surface of the cone (ϕ_c) are

(a) $\phi_b = B_0\pi R^2$; $\phi_c = 0$

(b) $\phi_b = -\frac{1}{2}B_0\pi R^2$; $\phi_c = \frac{1}{2}B_0\pi R^2$

(c) $\phi_b = 0$; $\phi_c = -B_0\pi R^2$

(d) $\phi_b = B_0\pi R^2$; $\phi_c = -B_0\pi R^2$

20.

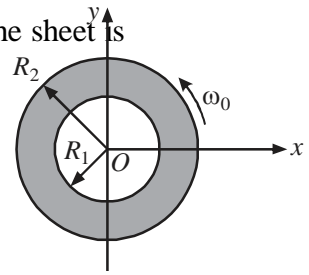

Consider a thin annular sheet, lying on the xy-plane, with R_1 and R_2 as its inner and outer radii, respectively. If the sheet carries a uniform surface-charge density σ and spins about the origin O with a constant angular velocity $\vec{\omega} = \omega_0\hat{z}$ then, the total current flow on the sheet is

(a) $\frac{2\sigma\omega_0(R_2^3 - R_1^3)}{3}$

(b) $\sigma\omega_0(R_2^3 - R_1^3)$

(c) $\frac{\pi\sigma\omega_0(R_2^3 - R_1^3)}{3}$

(d) $\frac{2\pi\sigma\omega_0(R_2 - R_1)^3}{3}$

21. A radioactive nucleus has a decay constant λ and its radioactive daughter nucleus has a decay constant 10λ. At time $t = 0$, N_0 is the number of parent nuclei and there are no daughter nuclei present. $N_1(t)$ and $N_2(t)$ are the number of parent and daughter nuclei present at time t, respectively. The ratio $N_2(t)/N_1(t)$ is

(a) $\frac{1}{9}\left[1 - e^{-9\lambda t}\right]$ (b) $\frac{1}{10}\left[1 - e^{-10\lambda t}\right]$ (c) $\left[1 - e^{-10\lambda t}\right]$ (d) $\left[1 - e^{-9\lambda t}\right]$

22.

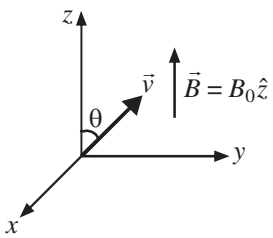

A uniform magnetic field $\vec{B} = B_0\hat{z}$, where $B_0 > 0$ exists as shown in the figure. A charged particle of mass m and charge $q\,(q > 0)$ is released at the origin, in the yz-plane, with a velocity $\vec{v}$ directed at an angle $\theta = 45°$ with respect to the positive z-axis. Ignoring gravity, which one of the following is TRUE ?

(a) The initial acceleration $\vec{a} = \frac{qvB_0}{\sqrt{2}m}\hat{x}$.

(b) The initial acceleration $\vec{a} = \frac{qvB_0}{\sqrt{2}m}\hat{y}$.

(c) The particle moves in a circular path.

(d) The particle continuous in a straight line with constant speed.

23. For an ideal intrinsic semiconductor, the Fermi energy at 0 K
(a) lies at the top of the valence band.
(b) lies at the bottom of the conduction band.
(c) lies at the center of the bandgap.
(d) lies midway between center of the bandgap and bottom of the conduction band.

24. A circular loop of wire with radius R is centered at the origin of the xy-plane. The magnetic field at a point within the loop is, $\vec{B}(\rho, \phi, z, t) = k\rho^3 t^3 \hat{z}$, where k is a positive constant of appropriate dimensions. Neglecting the effects of any current induced in the loop, the magnitude of the induced e.m.f. in the loop at time 't' is

(a) $\frac{6\pi k t^2 R^5}{5}$ (b) $\frac{5\pi k t^2 R^5}{6}$ (c) $\frac{3\pi k t^2 R^5}{2}$ (d) $\frac{\pi k t^2 R^5}{2}$

25.

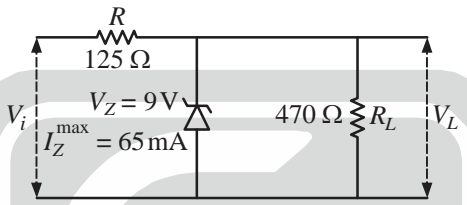

For the given circuit, $R = 125\,\Omega$, $R_L = 470\,\Omega$, $V_Z = 9$ V, and $I_Z^{\max} = 65$ mA. The minimum and maximum values of the input voltage ($V_i^{\min}$ and $V_i^{\max}$) for which the Zener diode will be in the 'ON' state are

(a) $V_i^{\min} = 9.0$ V and $V_i^{\max} = 11.4$ V (b) $V_i^{\min} = 9.0$ V and $V_i^{\max} = 19.5$ V
(c) $V_i^{\min} = 11.4$ V and $V_i^{\max} = 15.5$ V (d) $V_i^{\min} = 11.4$ V and $V_i^{\max} = 19.5$ V

26.

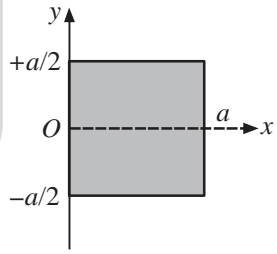

A square laminar sheet with side 'a' and mass M, has mass per unit area given by $\sigma(x) = \sigma_0\left[1 - \frac{x}{a}\right]$, (see figure). Moment of inertia of the sheet about y-axis is

(a) $\frac{Ma^2}{2}$ (b) $\frac{Ma^2}{4}$
(c) $\frac{Ma^2}{6}$ (d) $\frac{Ma^2}{12}$

27. A particle is subjected to two simple harmonic motions along the x and y axes, described by:

$$x(t) = a\sin(2\omega t + \pi) \text{ and } y(t) = 2a\sin(\omega t)$$

The resultant motion is given by

(a) $\frac{x^2}{a^2} + \frac{y^2}{4a^2} = 1$ (b) $x^2 + y^2 = 1$ (c) $y^2 = x^2\left(1 - \frac{x^2}{4a^2}\right)$ (d) $x^2 = y^2\left(1 - \frac{y^2}{4a^2}\right)$

28. For a certain thermodynamic system, the internal energy $U = PV$ and P is proportional to T^2. The entropy of the system is proportional to

(a) UV (b) $\sqrt{U/V}$ (c) $\sqrt{V/U}$ (d) $\sqrt{UV}$

CAREER ENDEAVOUR

29. The dispersion relation for certain type of waves is given by $\omega = \sqrt{k^2 + a^2}$, where k is the wave vector and 'a' is a constant. Which one of the following sketches represents v_g, the group velocity ?

(a) 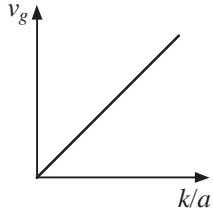

(b) 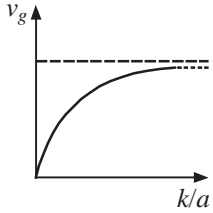

(c) 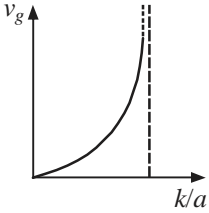

(d) 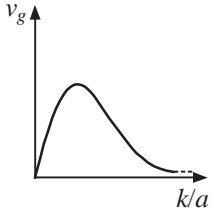

30. Consider a binary number with m digits, where m is an even number. This binary number has alternating 1's and 0's, with digit 1 in the highest place value. The decimal equivalent of this binary number is

(a) $2^m - 1$ (b) $\frac{(2^m - 1)}{3}$ (c) $\frac{(2^{m+1} - 1)}{3}$ (d) $\frac{2}{3}(2^m - 1)$

SECTION-B

Multiple Select Questions (MSQ)

Q.31 To Q.40 : Each carry TWO marks

31. Consider the 2×2 matrix $M = \begin{pmatrix} 0 & a \\ a & b \end{pmatrix}$; where $a, b > 0$. Then,

(a) M is a real symmetric matrix. (b) One of the eigenvalues of M is greater than b.
(c) One of the eigenvalues of M is negative. (d) Product of eigenvalues of M is b.

32. In the Compton scattering of electrons, by photons incident with wavelength λ,

(a) $\Delta\lambda/\lambda$ is independent of λ.
(b) $\Delta\lambda/\lambda$ increases with decreasing λ.
(c) there is no change in photon's wavelength for all angles of deflection of the photon.
(d) $\Delta\lambda/\lambda$ increases with increasing angle of deflection of the photon.

33.

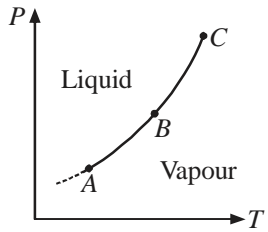

The figure shows a section of the phase boundary separating the vapour (1) and liquid (2) states of water in the $P-T$ plane. Here, C is the critical point. μ_1, v_1 and s_1 are the chemical potential, specific volume and specific entropy of the vapour phase respectively, while μ_2, v_2 and s_2 respectively denote the same for the liquid phase. Then,

(a) $\mu_1 = \mu_2$ along AB (b) $v_1 = v_2$ along AB (c) $s_1 = s_2$ along AB (d) $v_1 = v_2$ at the point C

34. A particle is executing simple harmonic motion with time period T. Let x, v and a denote the displacement, velocity and acceleration of the particle, respectively, at time t. Then,

(a) aT/x does not change with time.
(b) $(aT + 2\pi v)$ does not change with time.
(c) x and v are related by an equation of a straight line.
(d) v and a are related by an equation of an ellipse.

35. A linearly polarized light beam travels from origin to point $A(1, 0, 0)$. At the point A, the light is reflected by a mirror towards point $B(1, -1, 0)$. A second mirror located at point B then reflects the light towards point $C(1,-1,1)$. Let $\hat{n}(x, y, z)$ represent the direction of polarization of light at (x, y, z).

(a) If $\hat{n}(0,0,0) = \hat{y}$, then $\hat{n}(1,-1,1) = \hat{x}$
(b) If $\hat{n}(0,0,0) = \hat{z}$, then $\hat{n}(1,-1,1) = \hat{y}$
(c) If $\hat{n}(0,0,0) = \hat{y}$, then $\hat{n}(1,-1,1) = \hat{y}$
(d) If $\hat{n}(0,0,0) = \hat{z}$, then $\hat{n}(1,-1,1) = \hat{x}$

36. Let (r, θ) denote the polar coordinates of a particle moving in a plane. If $\hat{r}$ and $\hat{\theta}$ represents the corresponding unit vectors, then

(a) $\frac{d\hat{r}}{d\theta} = \hat{\theta}$
(b) $\frac{d\hat{r}}{dr} = -\hat{\theta}$
(c) $\frac{d\hat{\theta}}{d\theta} = -\hat{r}$
(d) $\frac{d\hat{\theta}}{dr} = \hat{r}$

37. The electric field associated with an electromagnetic radiation is given by $E = a(1+\cos\omega_1 t)\cos\omega_2 t$. Which of the following frequencies are present in the field ?

(a) ω_1
(b) $\omega_1 + \omega_2$
(c) $|\omega_1 - \omega_2|$
(d) ω_2

38. A string of length L is stretched between two points $x = 0$ and $x = L$ and the endpoints are rigidly clamped. Which of the following can represent the displacement of the string from the equilibrium position ?

(a) $x\cos\left(\frac{\pi x}{L}\right)$
(b) $x\sin\left(\frac{\pi x}{L}\right)$
(c) $x\left(\frac{x}{L}-1\right)$
(d) $x\left(\frac{x}{L}-1\right)^2$

39. The Boolean expression $Y = \overline{PQ}R + Q\overline{R} + \overline{P}QR + PQR$ simplifies to

(a) $\overline{P}R + Q$
(b) $PR + \overline{Q}$
(c) $P + R$
(d) $Q + R$

40.

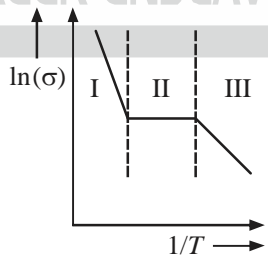

For an n-type silicon, an extrinsic semiconductor, the natural logarithm of normalized conductivity (σ) is plotted as a function of inverse temperature. Temperature interval-I corresponds to the intrinsic regime, interval-II corresponds to saturation regime-III corresponds to the freeze-out regime, respectively. Then,

(a) the magnitude of the slope of the curve in the temperature interval-I is proportional to the bandgap, E_g.
(b) the magnitude of the slope of the curve in the temperature interval-III is proportional to the ionization energy of the donor, E_d.
(c) in the temperature interval-II, the carrier density in the conduction band is equal to the density of donors.
(d) in the temperature interval-III, all the donor levels are ionized.

SECTION-C

Numerical Answer Type (NAT)

Q.41 To Q.50 : Each carry ONE mark

41. The integral $\iint (x^2 + y^2)\, dx\, dy$ over the area of a disk of radius 2 in the xy-plane is _____ π.

42.

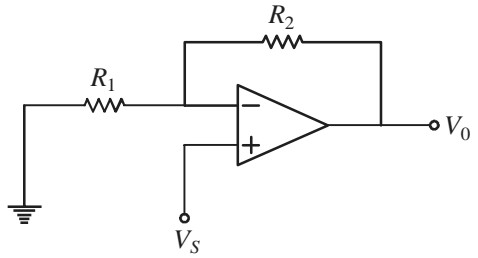

For the given operational amplifier circuit $R_1 = 120\,\Omega$, $R_2 = 1.5\text{ k}\Omega$ and $V_S = 0.6\text{ V}$, then the output current I_0 is _____ mA.

43.

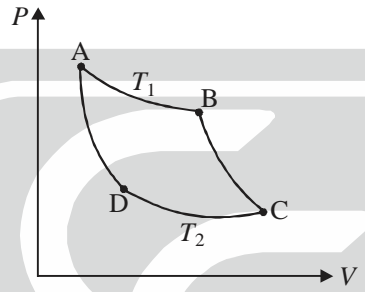

For an ideal gas, AB and CD are two isothermals at temperatures T_1 and T_2 $(T_1 > T_2)$, respectively. AD and BC represent two adiabatic paths as shown in figure.

Let V_A, V_B, V_C and V_D be the volumes of the gas at A, B, C and D respectively. If $\frac{V_C}{V_B} = 2$, then $\frac{V_D}{V_A}$ is equal to _____.

44. A satellite is revolving around the Earth in a closed orbit. The height of the satellite above Earth's surface at perigee and apogee are 2500 km and 4500 km, respectively. Consider the radius of the Earth to be 6500 km. The eccentricity of the satellite's orbit is _____. (Round off to one decimal place)

45. Three masses $m_1 = 1$, $m_2 = 2$ and $m_3 = 3$ are located on the x-axis such that their center of mass is at $x = 1$. Another mass $m_4 = 4$ is placed at x_0 and the new center of mass is at $x = 3$. The value of x_0 is _____.

46. A normal human eye can distinguish two objects separated by 0.35 m when viewed from a distance of 1.0 km. The angular resolution of eye is _____ seconds. (Round off to the nearest integer)

47. A rod with a proper length of 3 m moves along x-axis, making an angle of 30º with respect to the x-axis. If its speed is $c/2$ m/s, where c is the speed of light, the change in length due to Lorentz contraction is _____m.
(Round off to 2 decimal places) [Use: $c = 3 \times 10^8$ m/s]

48. Consider the Bohr model of hydrogen atom. The speed of an electron in the second orbit ($n = 2$) is _____ $\times 10^6$ m/s. (Round off to 2 decimal places)
[Use: $h = 6.63 \times 10^{-34}$ J-s, $e = 1.6 \times 10^{-19}$ C, $\varepsilon_0 = 8.85 \times 10^{-12}\ \text{C}^2\text{m}^2/\text{N}$]

49. Consider a unit circle C in the xy-plane with center at the origin. The line integral of the vector field, $\vec{F}(x, y, z) = -2y\hat{x} - 3z\hat{y} + x\hat{z}$, taken anticlockwise over C is _____ π.

50. Consider a p-n junction at $T = 300$ K. The saturation current density at reverse bias is $-20\ \mu\text{A/cm}^2$. For this device, a current density of magnitude $10\ \mu\text{A/cm}^2$ is realized with a forward bias voltage, V_F. The same magnitude of current density can also be realized with a reverse bias voltage, V_R. The value of $|V_F/V_R|$ is _____. (Round off to 2 decimal places)

Q.51 To Q.60 : Each carry TWO marks

51. Consider the second order ordinary differential equation, $y'' + 4y' + 5y = 0$. If $y(0) = 0$ and $y'(0) = 1$, then the value of $y(\pi/2)$ is _____. (Round off to 3 decimal places)

52. A box contains a mixture of two different ideal monoatomic gases, 1 and 2, in equilibrium at temperature T. Both gases are present in equal proportions. The atomic mass for gas 1 is m, while the same for gas 2 is $2m$. If the r.m.s. speed of a gas molecule selected at random is $v_{\text{r.m.s.}} = x\sqrt{k_B T/m}$, then x is _____.
(Round off to 2 decimal places)

53. A hot body with constant heat capacity 800 J/K at temperature 925 K is dropped gently into a vessel containing 1 kg of water at temperature 300 K and the combined system is allowed to reach equilibrium. The change in the total entropy ΔS is _____J/K. (Round off to 1 decimal place)
[Take the specific heat capacity of water to be 4200 J/kg-K. Neglect any loss of heat to the vessel and air and change in the volume of water]

54.

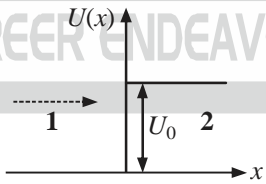

Consider an electron with mass m and energy E moving along the x-axis towards a finite step potential of height U_0 as shown in the figure. In region-1 ($x < 0$), the momentum of the electron is $p_1 = \sqrt{2mE}$.

The reflection co-efficient at the barrier is given by $R = \left(\dfrac{p_1 - p_2}{p_1 + p_2}\right)^2$, where p_2 is the momentum in region-2. If, in the limit $E \gg U_0$, $R \approx \dfrac{U_0^2}{nE^2}$, then the integer '$n$' is _____.

55. A current density for a fluid flow is given by,

$$\vec{J}(x, y, z, t) = \frac{8e^t}{(1 + x^2 + y^2 + z^2)}\hat{x}$$

At time $t = 0$, the mass density $\rho(x, y, z, 0) = 1$. Using the equation of continuity, $\rho(1, 1, 1, 1)$ is found to be _____. (Round off to 2 decimal places)

56. The work done in moving a –5 μC charge in an electron field $\vec{E} = (8r\sin\theta\,\hat{r} + 4r\cos\theta\,\hat{\theta})$ V/m, from a point $A(r,\theta) = \left(10, \frac{\pi}{6}\right)$ to a point $B(r,\theta) = \left(10, \frac{\pi}{2}\right)$, is _____ mJ.

57. A pipe of 1 m length is closed at one end. The air column in the pipe resonates at its fundamental frequency of 400 Hz. The number of nodes in the sound wave formed in the pipe is _____.
[Speed of sound = 320 m/s]

58. The critical angle of a crystal is 30º. Its Brewster angle is _____ degrees.
(Round off to the nearest integer)

59. In an LCR series circuit, a non-inductive resistor of 150 Ω, a coil of 0.2 H inductance and negligible resistance, and a 30 μF capacitor are connected across an ac power source of 220 V, 50 Hz. The power loss across the resistor is _____ W. (Round off to 2 decimal places)

60. A charge q is uniformly distributed over the volume of a dielectric sphere of radius 'a'. If the dielectric constant $\varepsilon_r = 2$, then the ratio of the electrostatic energy stored inside the sphere to that stored outside is _____.
(Round off to 1 decimal place)

CAREER ENDEAVOUR